LIBRARY
04 DEC 2009
Eastern University, Sri Lanka.

EASTERN UNIVERSITY, SRI LANKA
FIRST YEAR FIRST SEMESTER EXAMINATION IN AGRICULTURE-2006/2007
(EXTERNAL DEGREE)
AEN 1101- ENGINEERING DRAWING (1:00/30)

Time: 02 Hours

Index No: .....

Answer all Questions

01. Free Hand Drawing

(a)

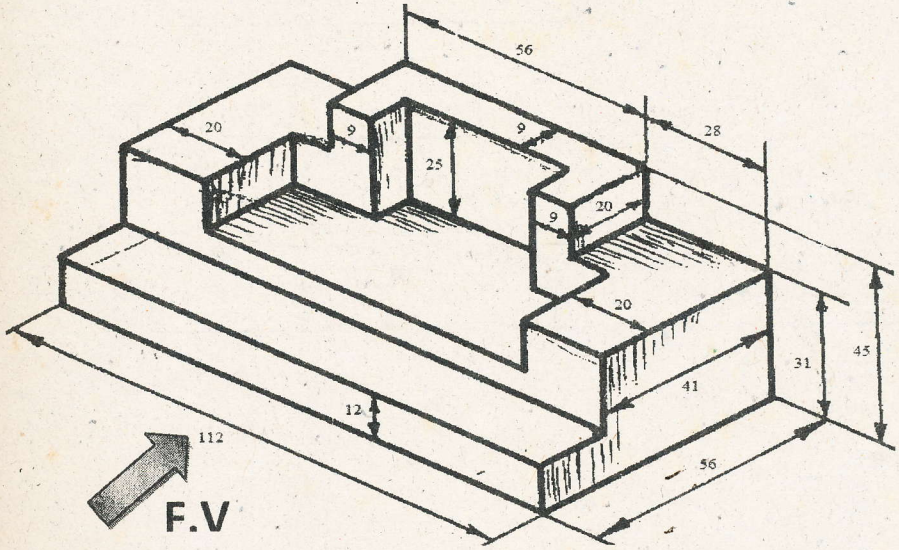

Sketch the third angle orthographic projections for an isometric view of an object given below. (All dimensions in centimeter) (15 Minutes)

(P.T.O)

(b)

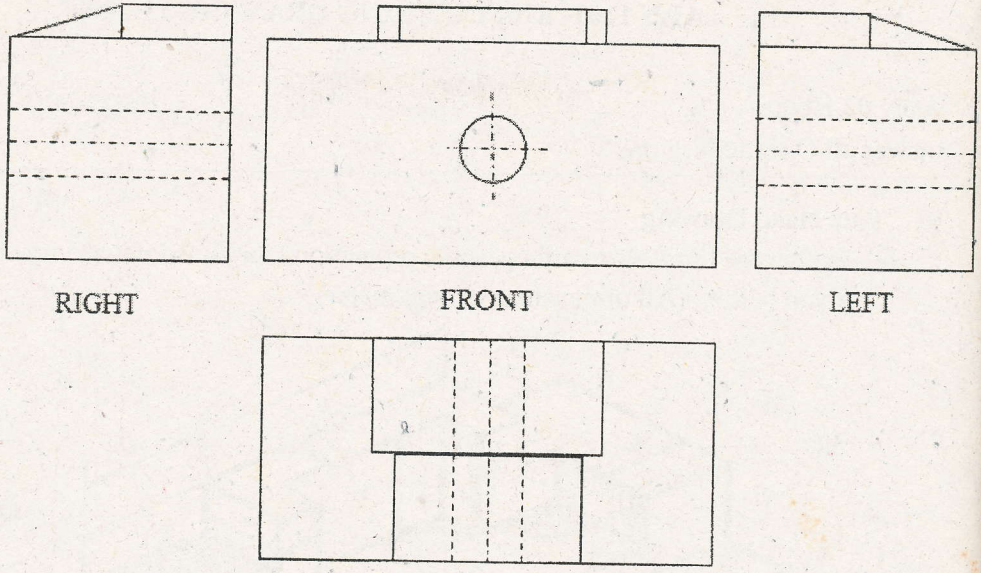

Sketch the isometric view of the first angle orthographic projection given below.

(15 Minute

(P

02).

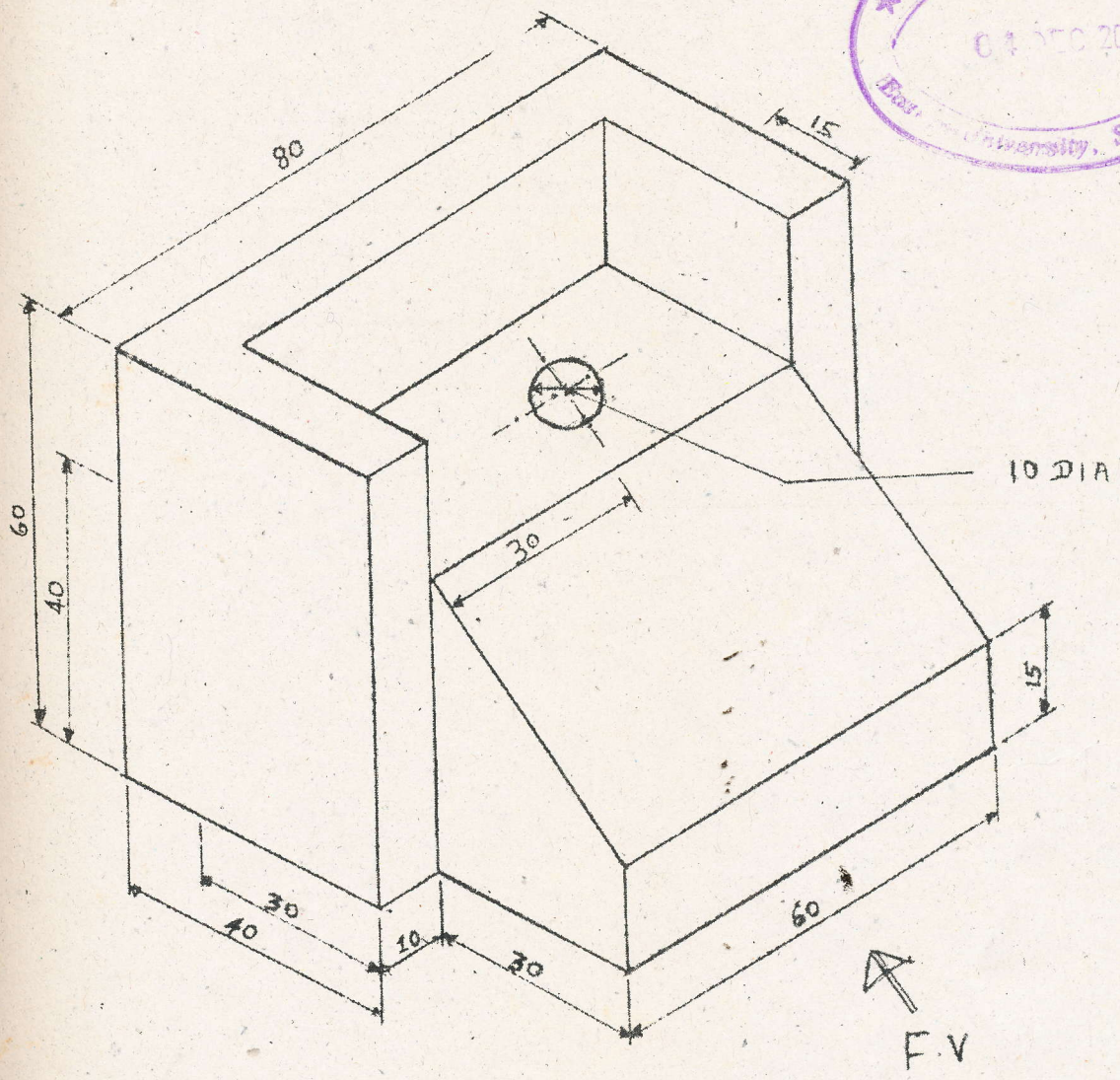

Draw the third angle orthographic projections for an isometric view of an object given below. (All dimensions in centimeter) (90 Minutes)

LIBRARY
04 DEC 2009
Eastern University, Sri Lanka